Converting improper fractions to mixed numbers

1

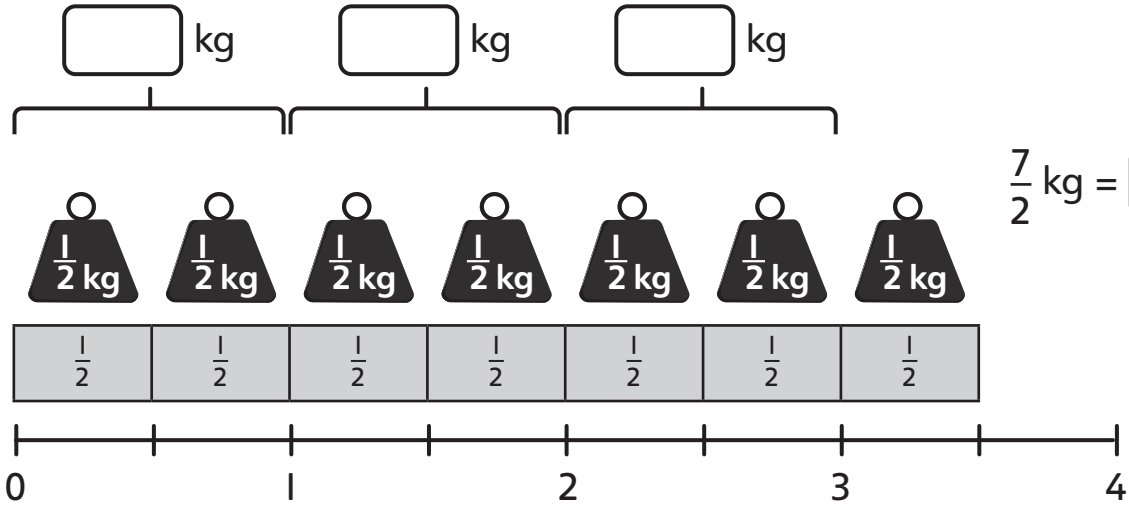

a) Each weight has a mass of $\frac{1}{2}$ kg. Write the total mass of the weights as a mixed number.

$\frac{7}{2}$ kg = $\frac{\square}{\square}$ kg

b)

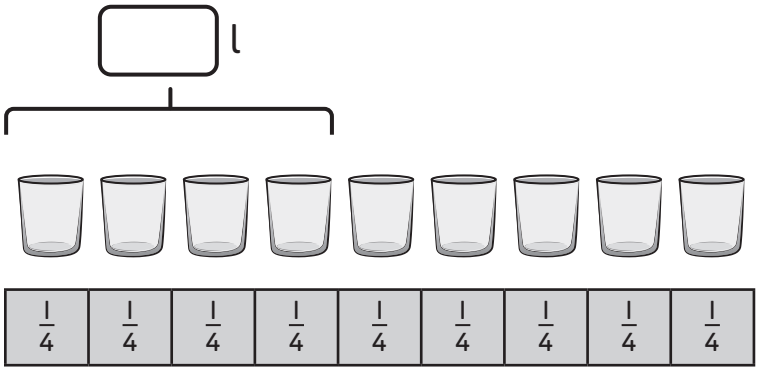

Each glass holds $\frac{1}{4}$ litre of juice. Write the total volume of juice as a mixed number.

$\frac{\square}{\square}$ litres = $\frac{\square}{\square}$ litres

c)

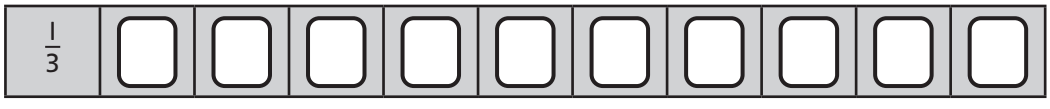

Aki has $\frac{11}{3}$ metres of ribbon. Write this as a mixed number.

$\frac{11}{3} = \frac{\square}{\square}$

© Pearson Education Ltd 2018